BABY NEST

FISHERMAN AND HIS FRIEND CRAB ARE GOING TO THE POND, CAN YOU HELP THEM?

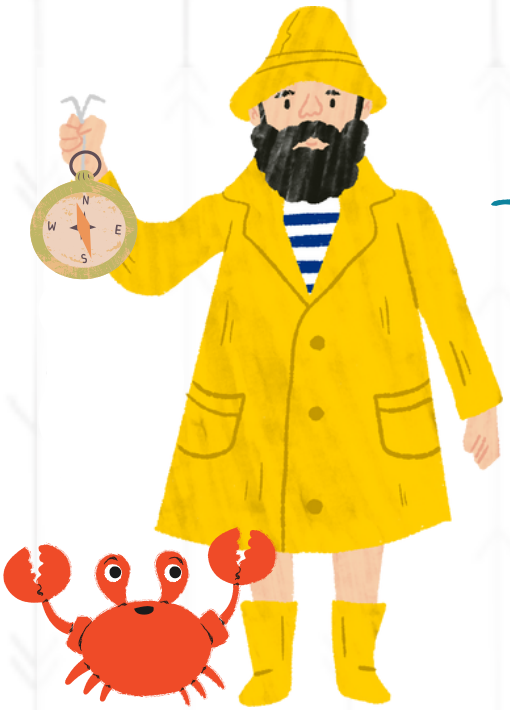

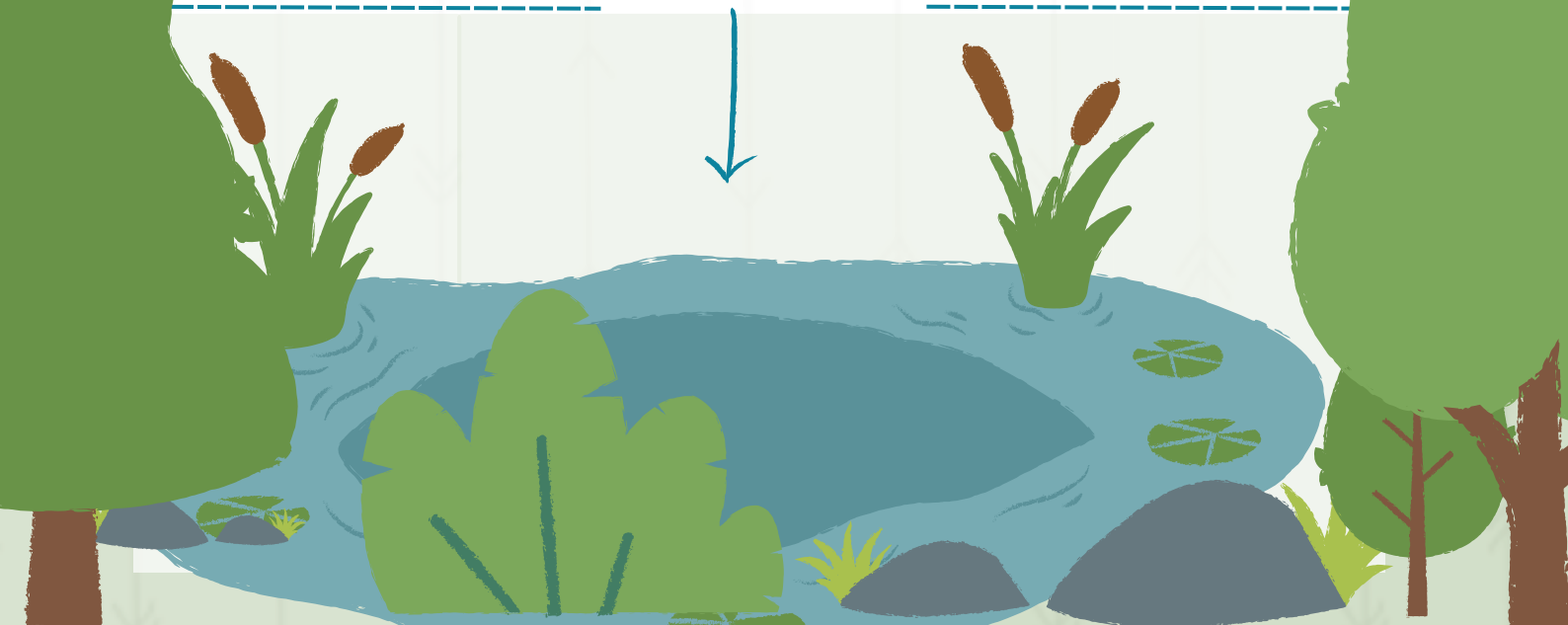

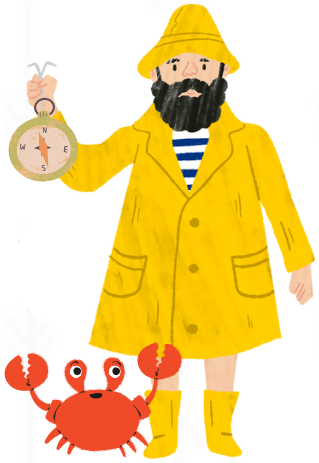

CAN YOU HELP FISHERMAN AND HIS FRIEND CRAB WITH MATCHING PAIRS?

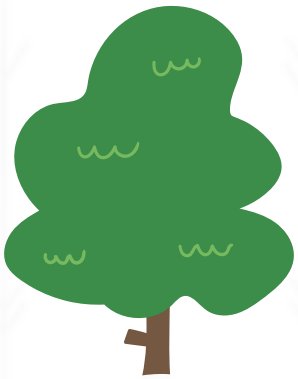

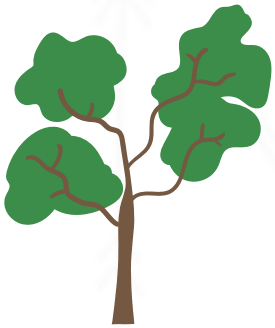

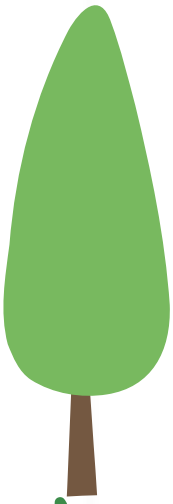

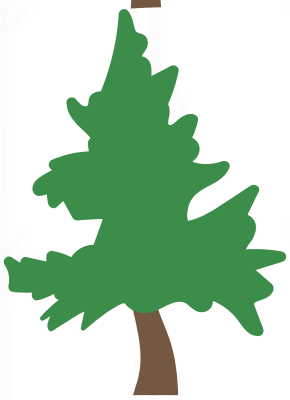

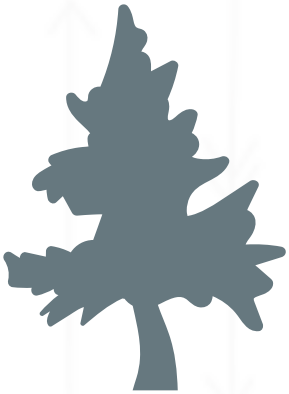

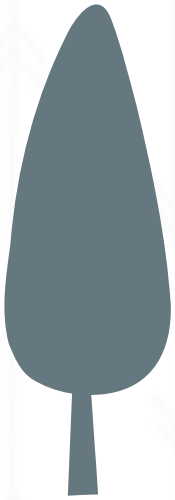

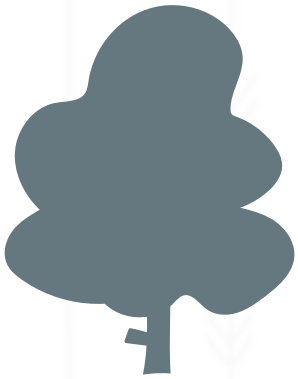

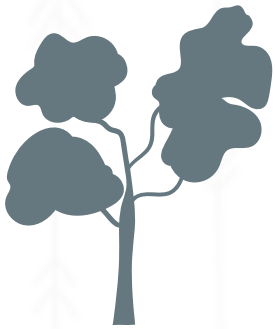

BABY NEST

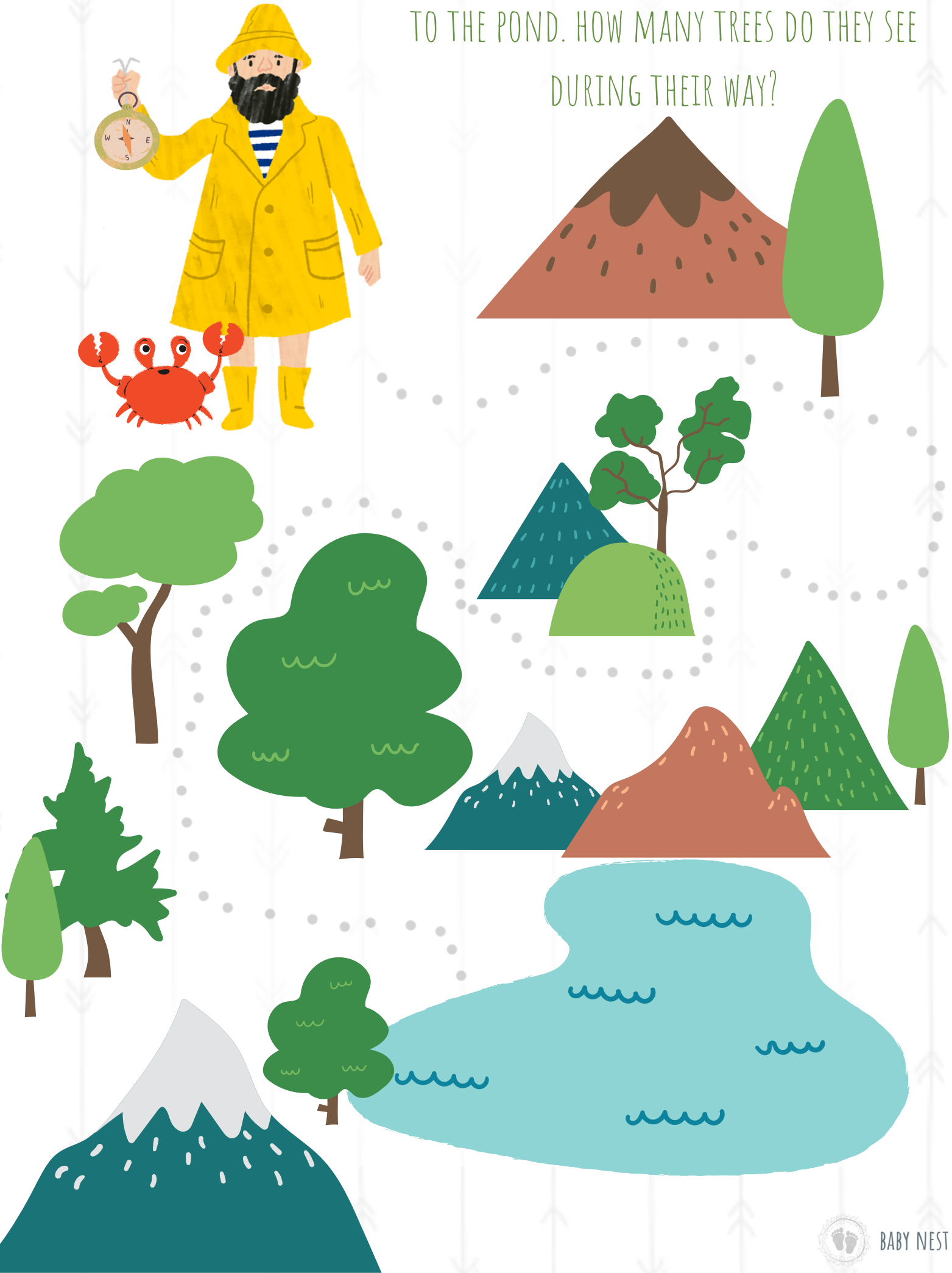

FISHERMAN AND HIS FRIEND CRAB ARE GOING TO THE POND. HOW MANY TREES DO THEY SEE DURING THEIR WAY?

BABY NEST

BABY NEST

FISHERMAN IS COUNTING THINGS AROUND THE POND, CAN YOU HELP HIM?

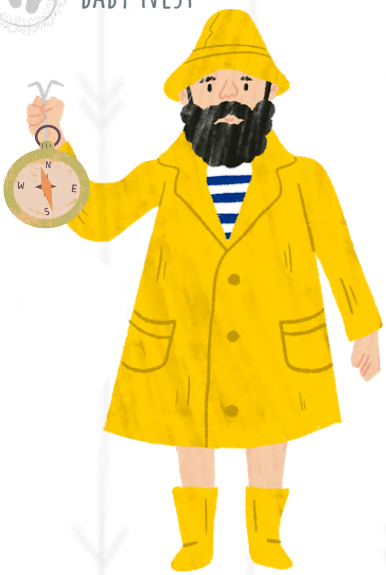

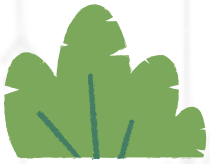

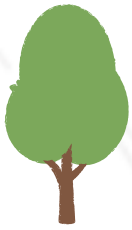

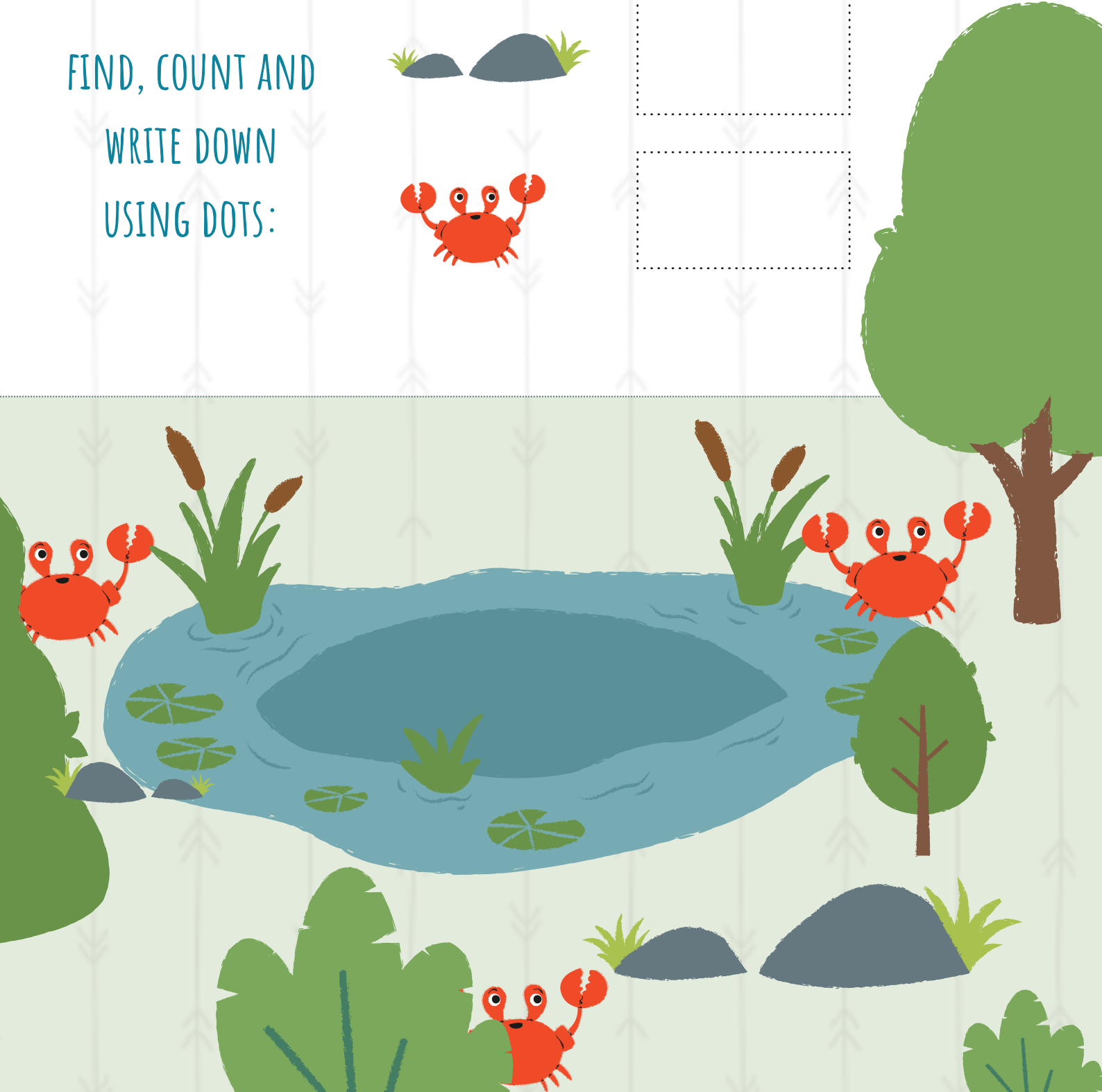

FIND, COUNT AND WRITE DOWN USING DOTS:

BABY NEST

CLAP OUT:

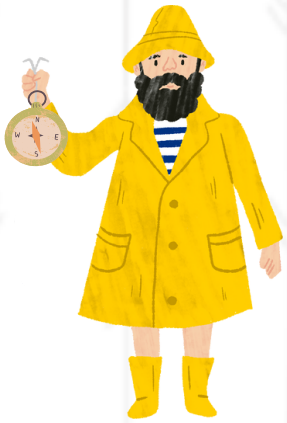

FISH - ER - MAN

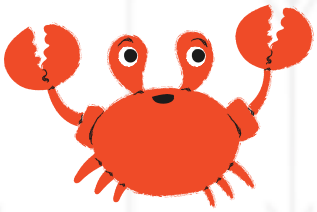

CRAB

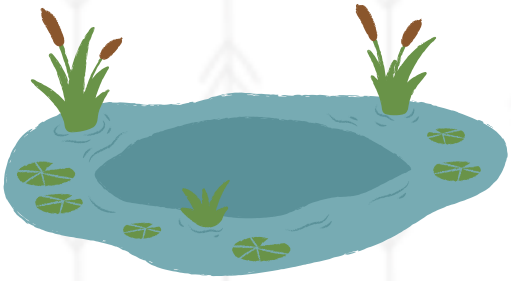

POND

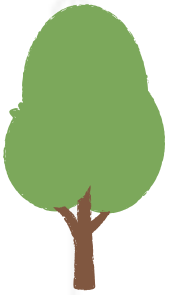

TREE

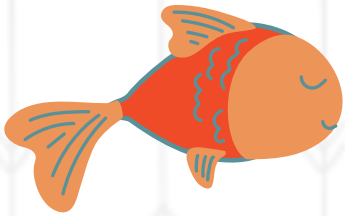

LI - TTLE - FISH

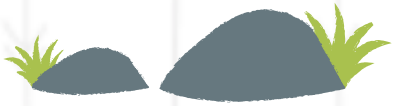

STONES